3D Shapes

twinkl

twinkl
Quality Standard
Approved

Can you name the shape?

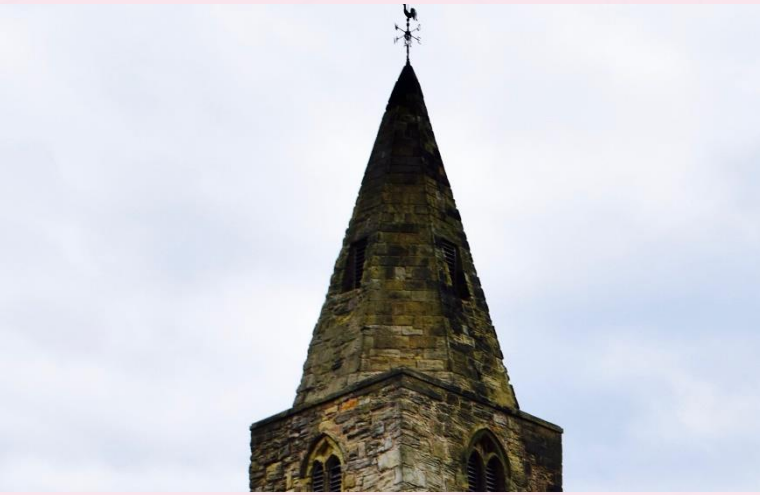

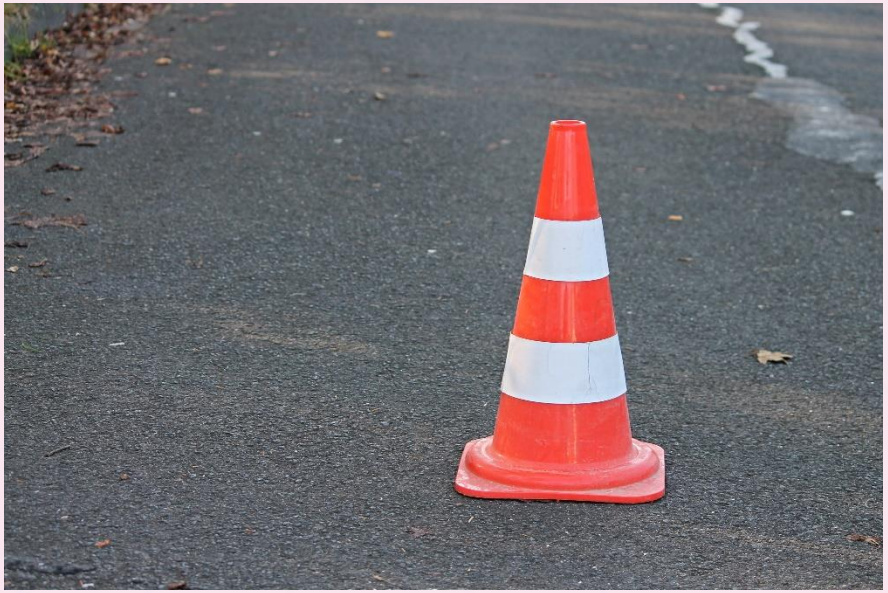

Click here to reveal the answer

cone

twinkl.com

Can you name the shape?

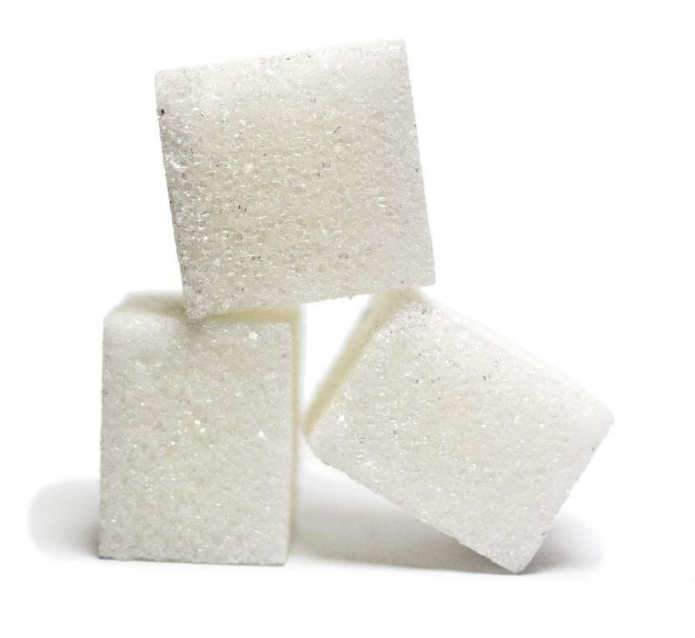

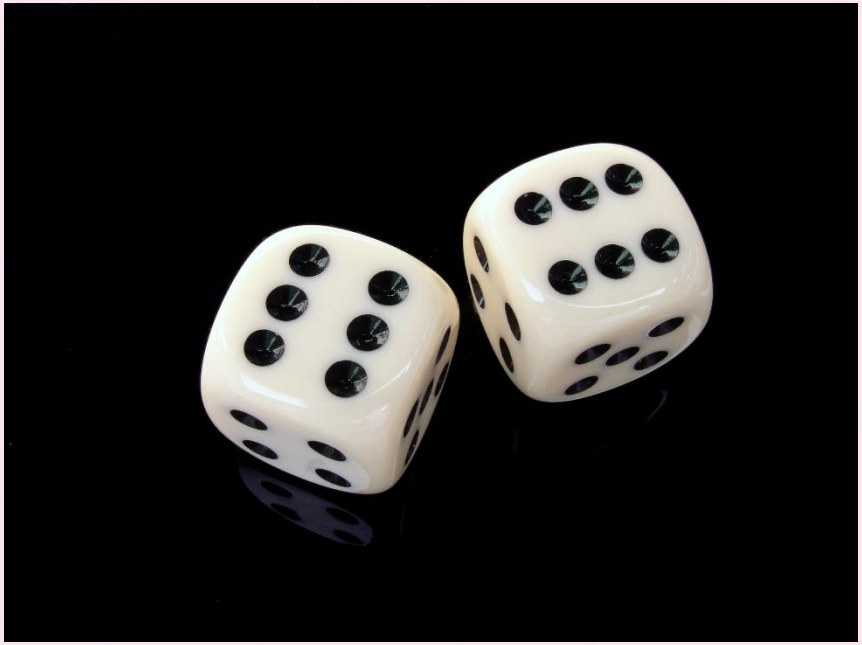

Click here to reveal the answer

cube

twinkl.com

Can you name the shape?

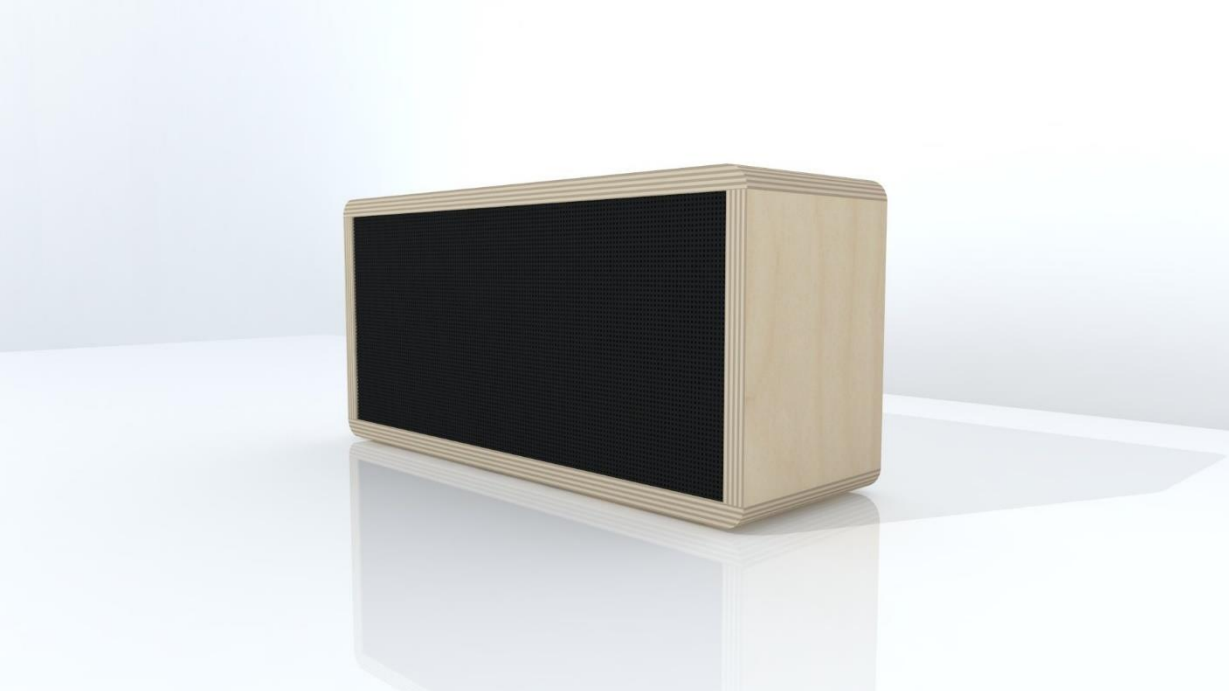

Click here to reveal the answer

cuboid

twinkl.com

Can you name the shape?

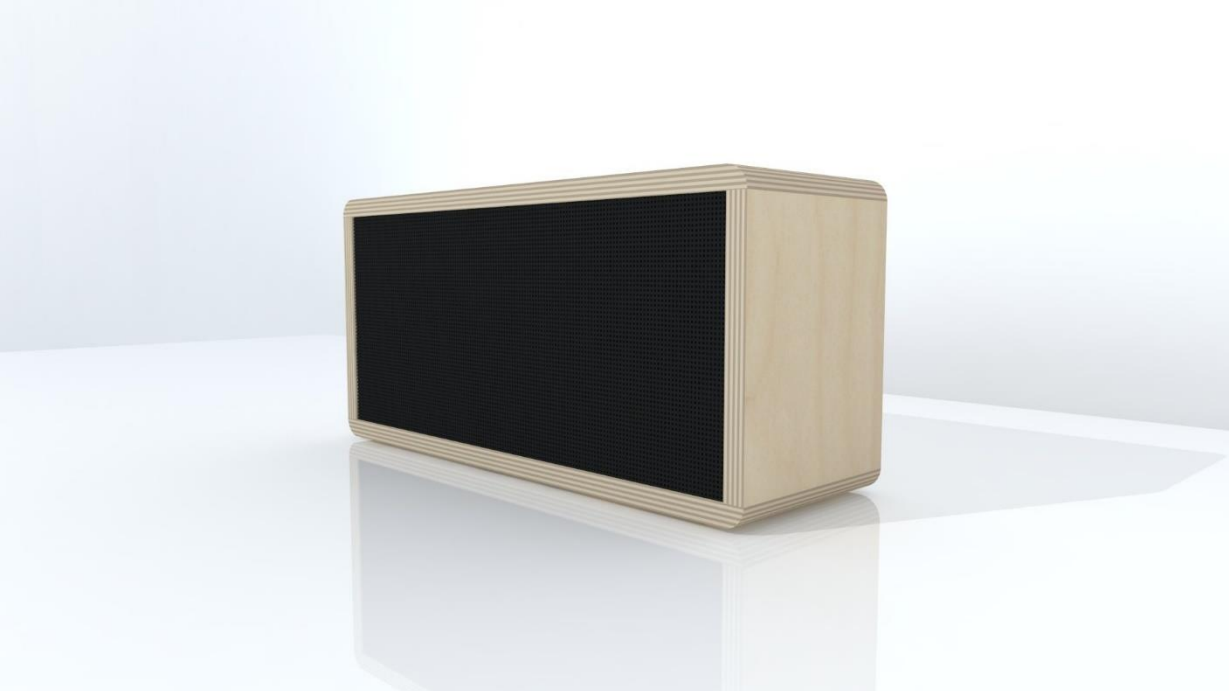

Click here to reveal the answer

Rectangular prism

twinkl.com

Can you name the shape?

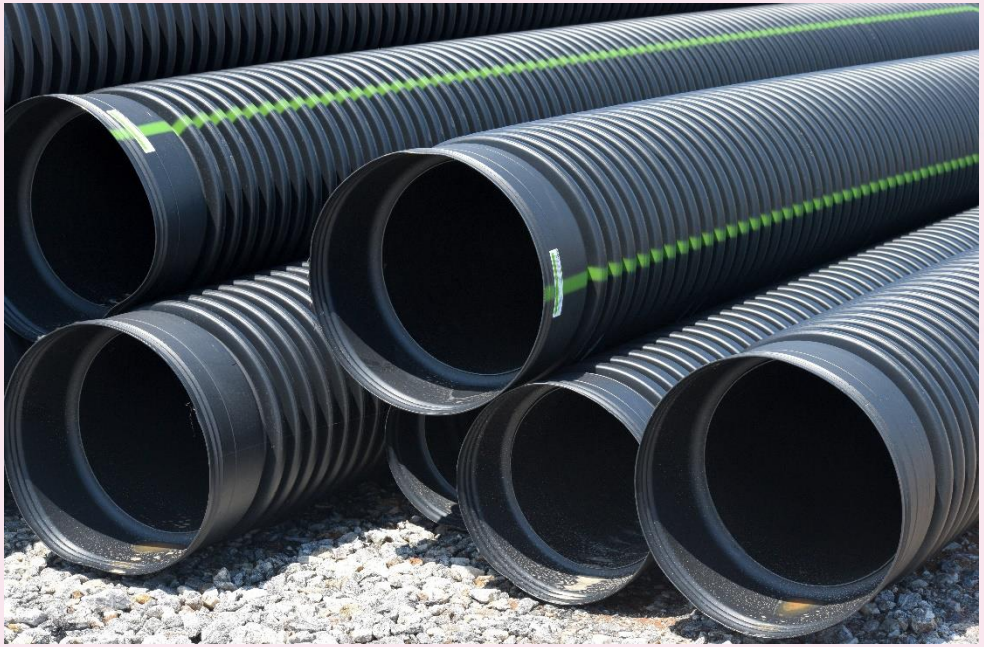

Click here to reveal the answer

cylinder

twinkl.com

Can you name the shape?

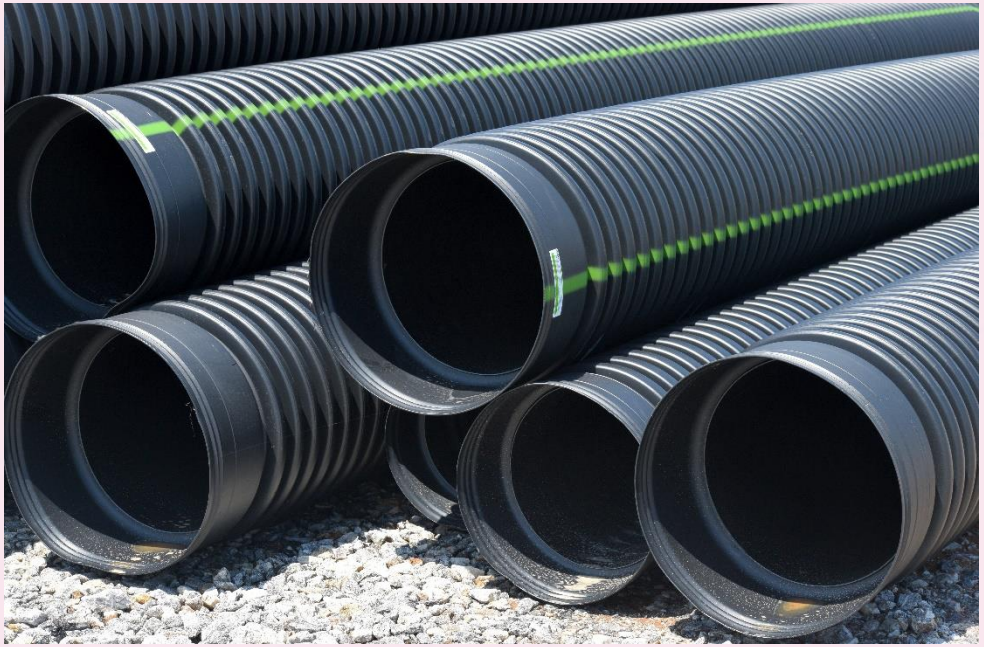

Click here to reveal the answer

circular prism

twinkl.com

Can you name the shape?

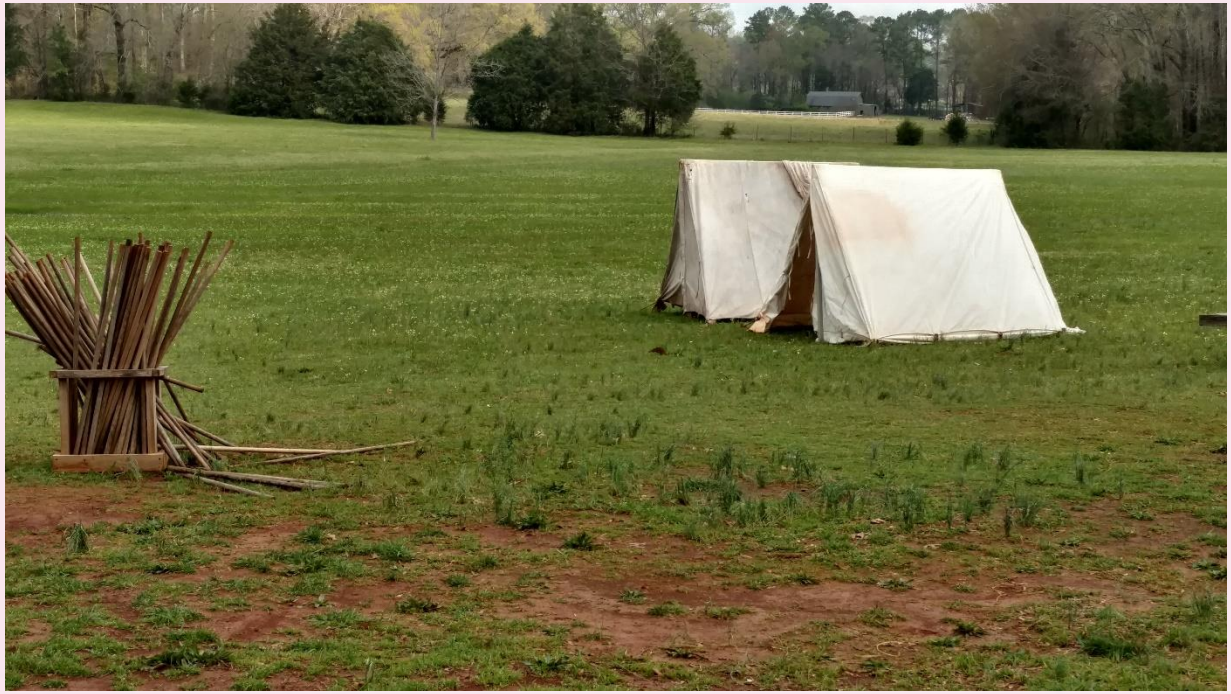

Click here to reveal the answer

triangular prism

twinkl.com

Can you name the shape?

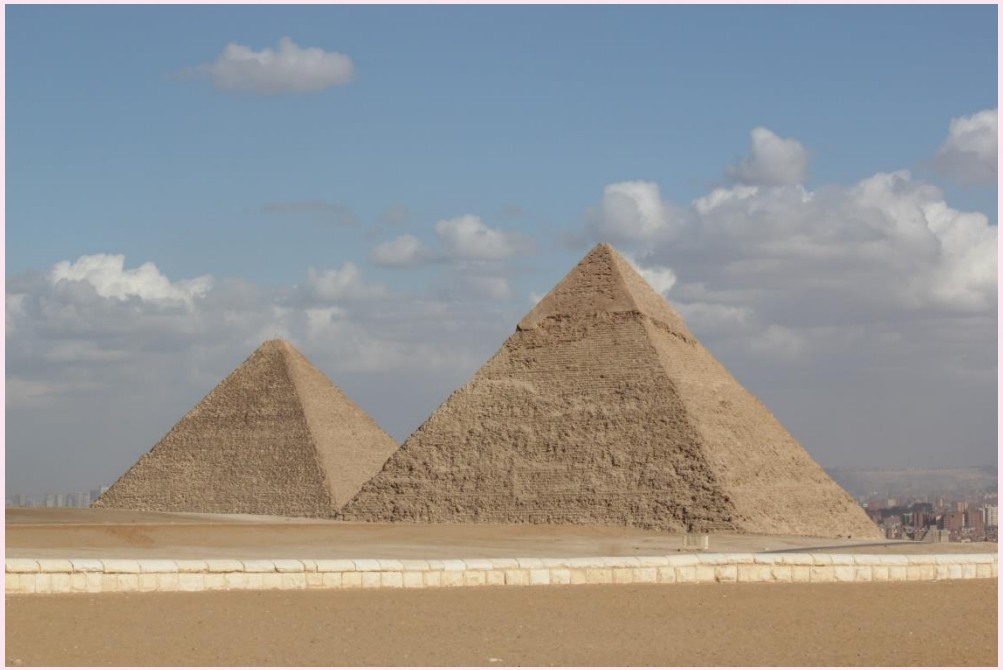

Click here to reveal the answer

pyramid

twinkl.com

Can you name the shape?

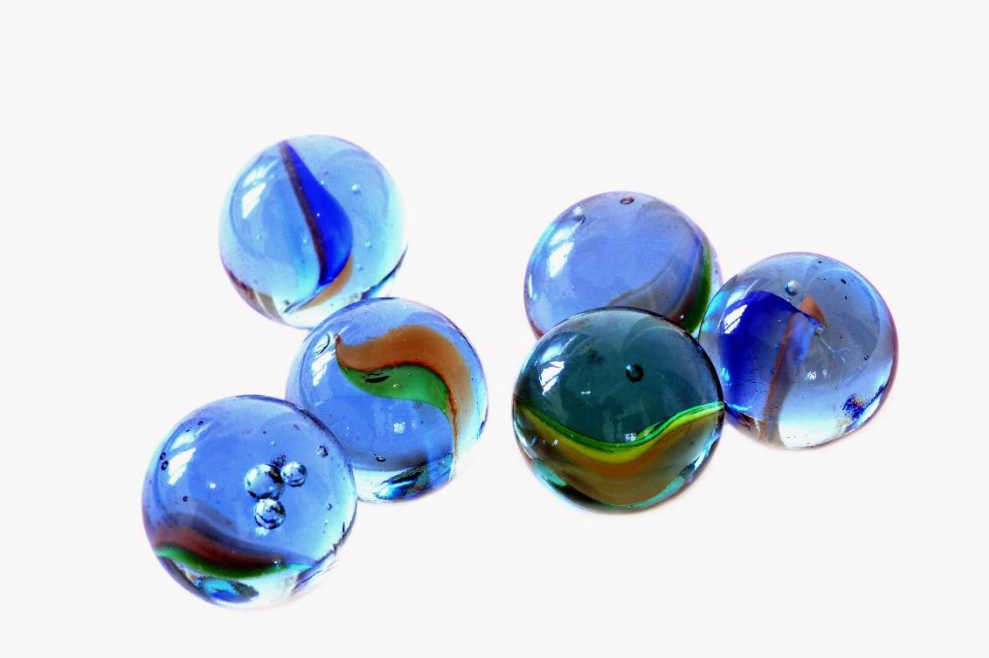

Click here to reveal the answer

sphere

twinkl.com

twinkl

twinkl
Quality Standard
Approved